Skyscrapers

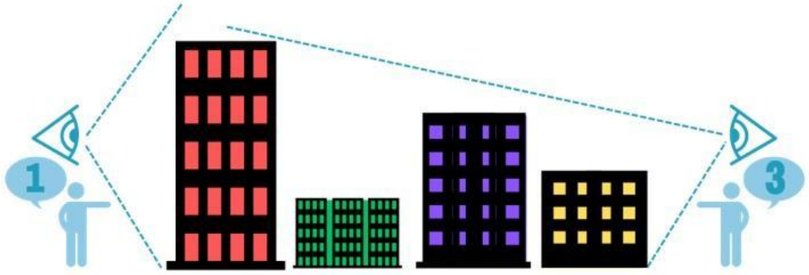

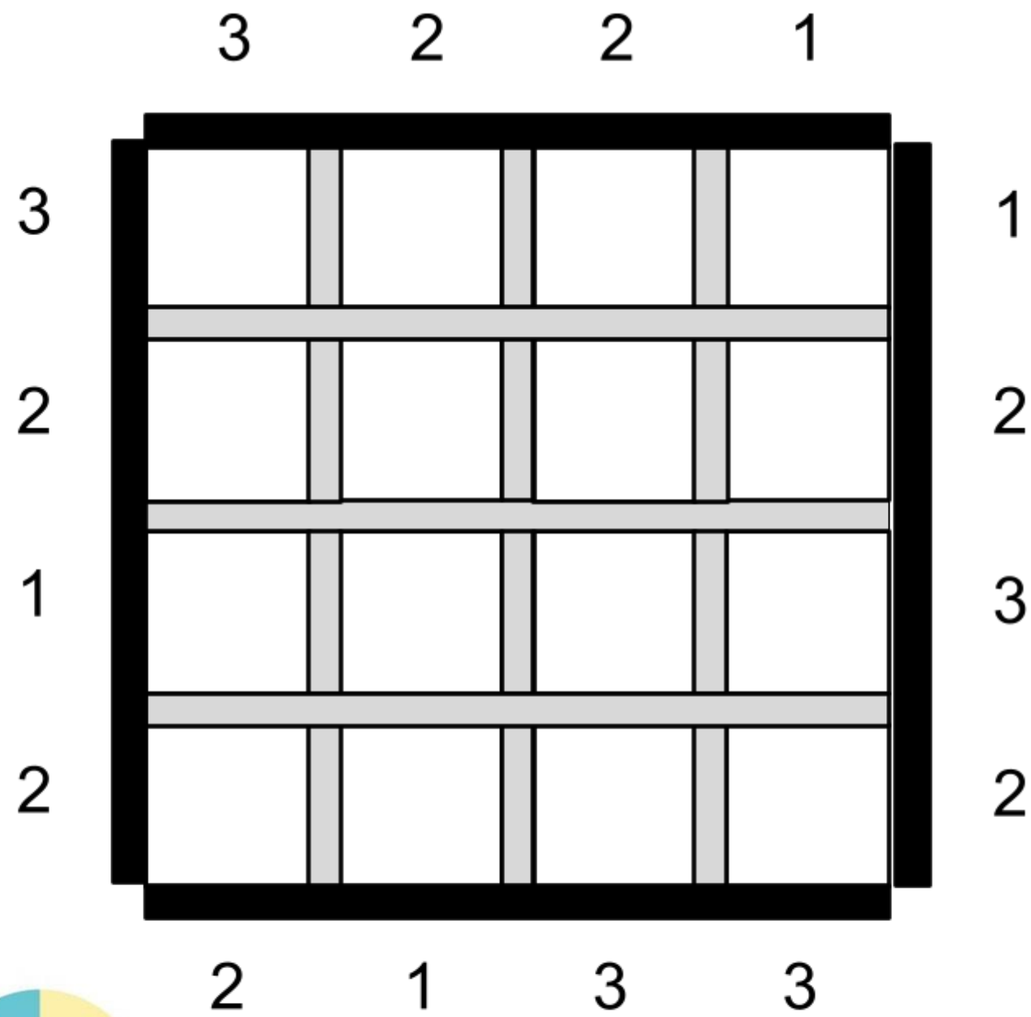

Fill the grid with the buildings.

Each row and column can have only one building of each height (colour).

The numbers indicate how many skyscrapers are visible from that point.

Co-funded by the European Union

Skyscrapers

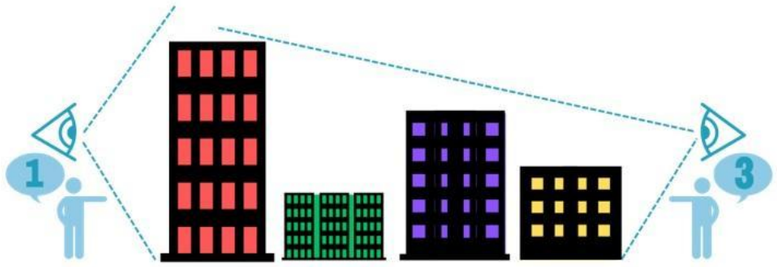

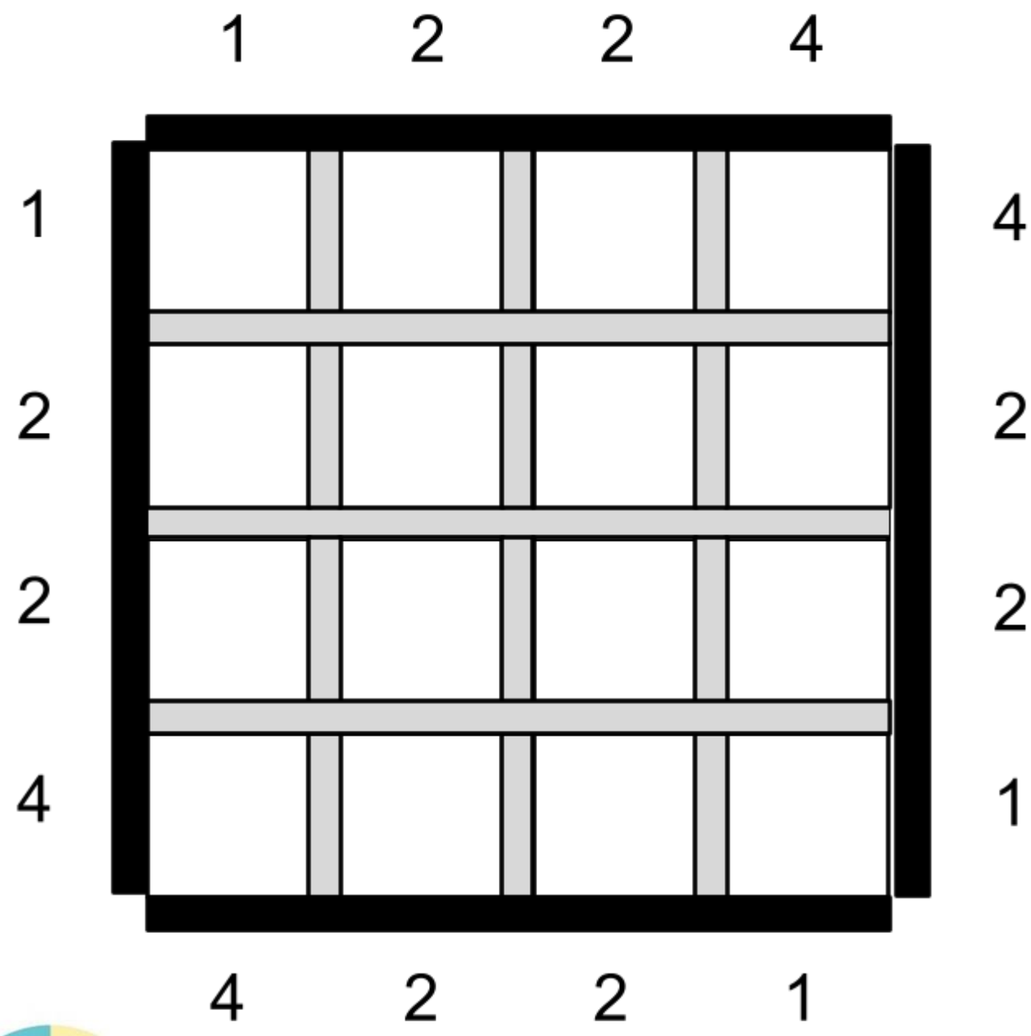

Fill the grid with the buildings.

Each row and column can have only one building of each height (colour).

The numbers indicate how many skyscrapers are visible from that point.

Co-funded by the European Union